National
Qualifications
2022

X807/76/12

# Biology
# Paper 1 — Multiple choice

THURSDAY, 19 MAY

9:00 AM – 9:40 AM

**Total marks — 25**

Attempt ALL questions.

**You may use a calculator.**

Instructions for the completion of Paper 1 are given on *page 02* of your answer booklet X807/76/02.

Record your answers on the answer grid on *page 03* of your answer booklet.

Space for rough work is provided at the end of this booklet.

Before leaving the examination room you must give your answer booklet to the Invigilator; if you do not, you may lose all the marks for this paper.

©

*X8077612*

A/SA

**Total marks — 25**

**Attempt ALL questions**

**1.**

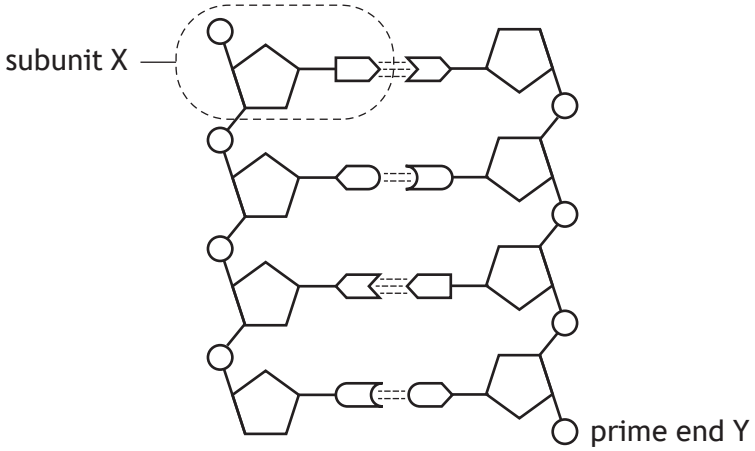

The diagram shows the structure of part of a DNA molecule.

Which row in the table identifies subunit X and prime end Y?

| | Subunit X | Prime end Y |
|---|---|---|
| A | nucleotide | 3′ |
| B | amino acid | 5′ |
| C | amino acid | 3′ |
| D | nucleotide | 5′ |

**2.** The list describes features of different chromosomes:

1. Circular shape.
2. Linear shape.
3. Associated with proteins.

Which of the descriptions apply to chromosomes in prokaryotes?

A 1 only

B 3 only

C 2 and 3 only

D 1, 2 and 3

**3.**

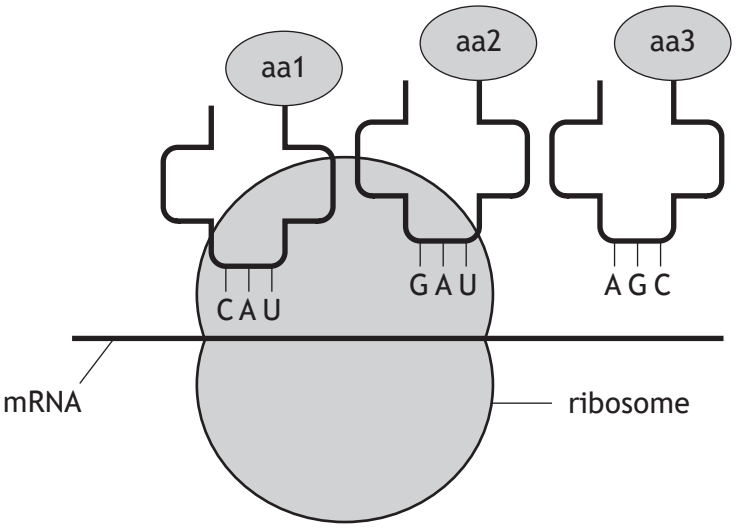

The diagram shows three tRNA molecules and their attached amino acids during translation.

Identify the **DNA** sequence that codes for the amino acid aa1.

A G T A
B G U A
C C A T
D C A U

**4.** Which row in the table describes research and therapeutic uses of stem cells?

| | **Research use** | **Therapeutic use** |
|---|---|---|
| A | To provide information on cell differentiation | To test drugs |
| B | To test drugs | To provide information on cell differentiation |
| C | To study how diseases develop | To repair damaged tissue |
| D | To repair damaged tissue | To regenerate damaged skin |

**[Turn over**

**5.** The protein dystrophin contains 3684 amino acids. A mutation in the dystrophin gene causes cells to produce a protein with 2428 amino acids.

Which type of mutation could have caused this?

A Nonsense

B Duplication

C Missense

D Inversion

**6.**

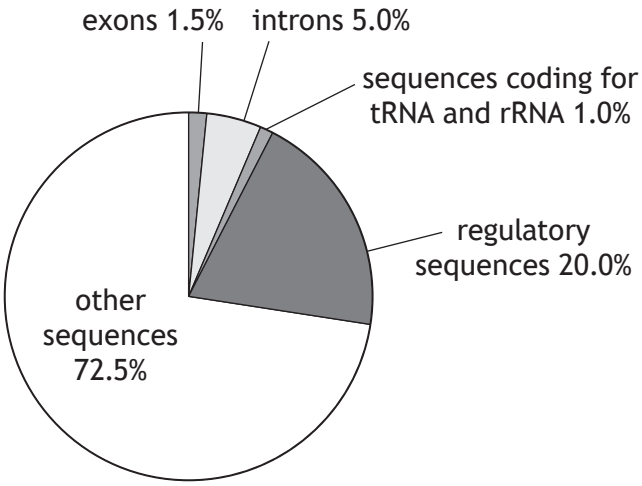

The pie chart shows the estimated composition of a genome.

The genome is estimated to contain 3200 million base pairs.

Calculate how many base pairs code for protein.

A 32 million

B 48 million

C 160 million

D 640 million

**7.**

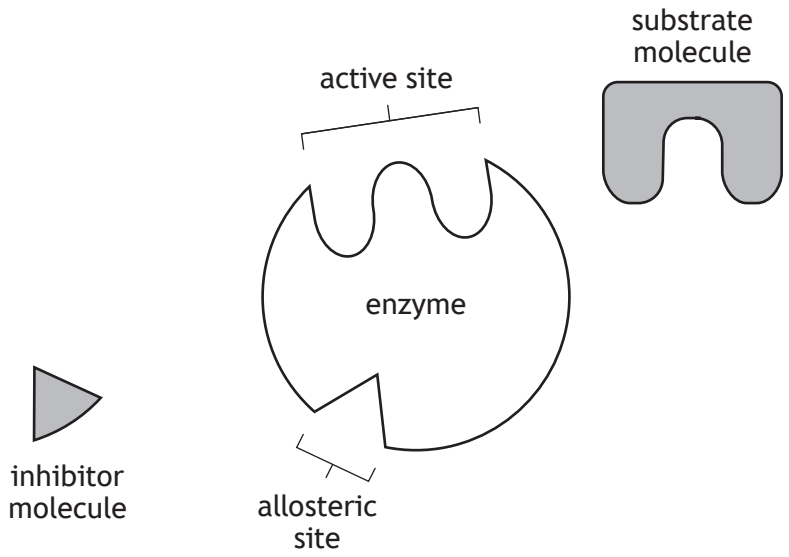

The diagram shows an enzyme and molecules that can bind to it.

Which of the following will change shape during induced fit?

A Active site

B Allosteric site

C Substrate molecule

D Inhibitor molecule

**[Turn over**

**8.**

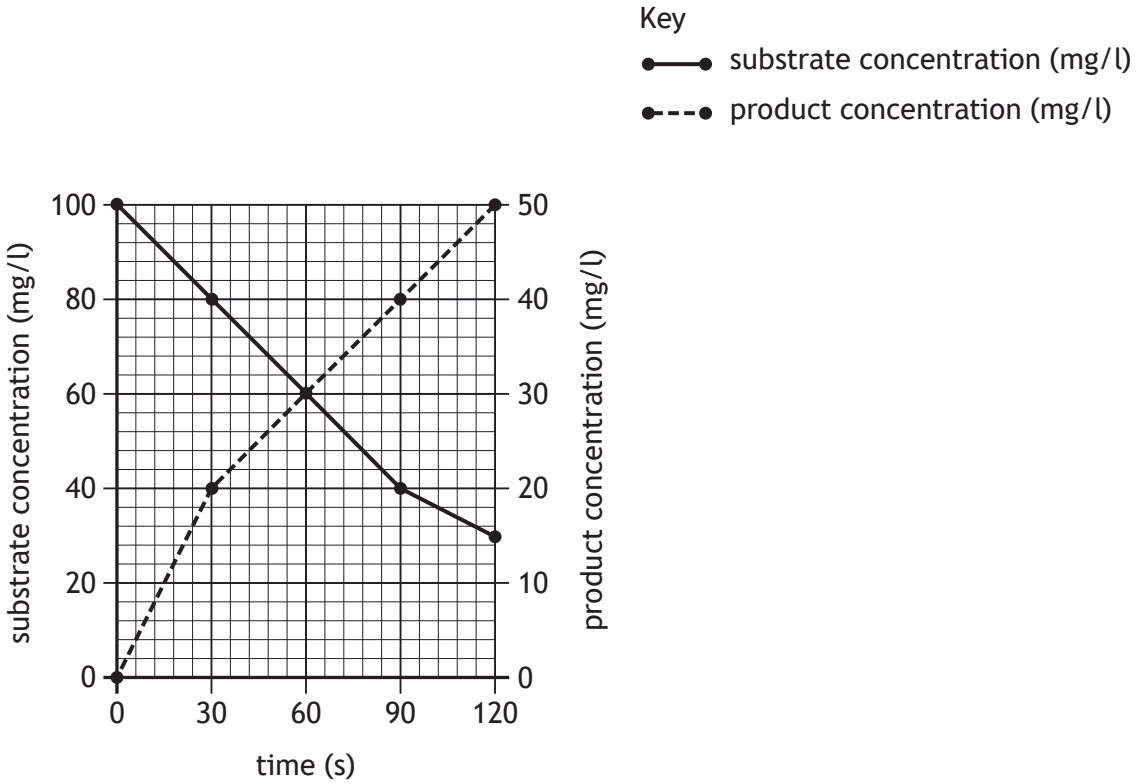

The graph shows the substrate and product concentrations during a reaction in a metabolic pathway.

At which time is the product concentration exactly 50% of the substrate concentration?

A 30 seconds

B 60 seconds

C 75 seconds

D 90 seconds

**9.** Test tubes each containing an enzyme solution with different concentrations of substrate were incubated. After 10 minutes enzyme activity was measured.

The results are shown in the table.

| | Enzyme activity (units) | | |
|---|---|---|---|
| **Substrate concentration (mol/l)** | **No inhibitor** | **Inhibitor X** | **Inhibitor Y** |
| 0.0 | 0.0 | 0.0 | 0.0 |
| 0.2 | 0.2 | 0.1 | 0.1 |
| 0.4 | 0.3 | 0.1 | 0.2 |
| 0.6 | 0.4 | 0.2 | 0.4 |
| 0.8 | 0.5 | 0.2 | 0.4 |
| 1.0 | 0.5 | 0.2 | 0.5 |

Which of the following statements is supported by the data?

A Inhibitor Y changes the shape of the active site.

B The optimum substrate concentration is 1.0 mol/l.

C Inhibitor X binds to the active site.

D Inhibitor Y is a competitive inhibitor.

**10.** Which of the following must be present in a living cell for glycolysis to occur?

A Glucose and ATP

B NADH and oxygen

C Glucose and oxygen

D ATP and NADH

**11.**

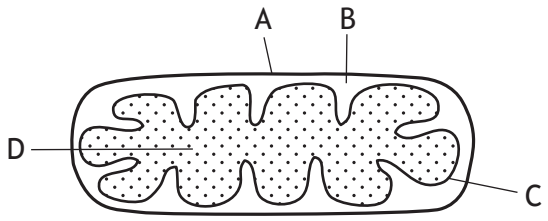

The main site of ATP synthesis is the electron transport chain. The diagram shows parts of a mitochondrion.

Identify the main site of ATP synthesis.

**12.** An experiment was carried out to investigate the effect of different respiratory substrates on the rate of respiration in yeast (*Saccharomyces cerevisiae*).

Resazurin dye was added to five test tubes containing this species of yeast, each with a different respiratory substrate. As yeast cells carry out respiration the dye changes colour.

This colour change was measured using a colorimeter.

Which feature of the experimental design allowed a valid conclusion to be drawn?

A The same species of yeast was used.

B Five different respiratory substrates were used.

C Respiration rate was measured using a colorimeter.

D Resazurin dye was used.

**13.** Which of the following statements about micro-organisms is correct?

A All micro-organisms require amino acids in their growth medium.

B Micro-organisms use a variety of metabolic substrates.

C Micro-organisms include bacteria and archaea only.

D Light can be used as an energy source by all micro-organisms grown in culture.

**14.** An experiment was carried out to determine how different types of sugar solution affect the growth rate of the bacteria *Escherichia coli* (*E. coli*).

Three flasks were set up each containing 25 $cm^3$ of either glucose, lactose, or fructose and 10 $cm^3$ of *E. coli* suspension. The flasks were incubated at 30 °C and viable cell counts were recorded every 20 minutes.

Identify the independent variable in this experiment.

A Time

B Growth rate of *E. coli*

C Type of sugar solution

D Viable cell count

**15.**

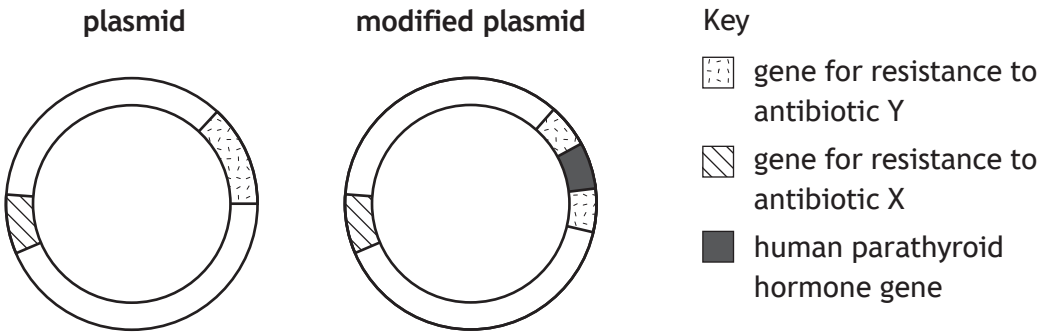

Human parathyroid hormone can be produced in bacterial cells by recombinant DNA technology. The diagram shows a plasmid before and after being modified by inserting the human parathyroid hormone gene. This disrupted the gene for resistance to antibiotic Y.

Bacterial cells were incubated with the modified plasmids and grown on nutrient media in three different Petri dishes.

The table shows the nutrient media used in each Petri dish.

| Petri dish | Nutrient medium |
|---|---|
| 1 | with antibiotic X only |
| 2 | with antibiotic Y only |
| 3 | with antibiotics X and Y |

In which Petri dish(es) would the human parathyroid hormone be produced?

A 1 only

B 2 only

C 1 and 3 only

D 2 and 3 only

**[Turn over**

**16.**

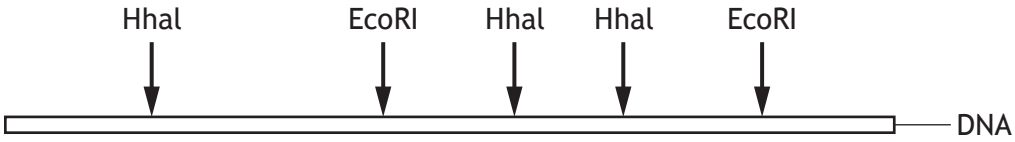

During recombinant DNA technology, restriction endonucleases are used to cut DNA into fragments. Each endonuclease recognises a specific DNA sequence called a restriction site.

The diagram shows a section of DNA and the restriction sites for two different endonucleases, EcoRI and Hhal.

Identify the number of DNA fragments that would be produced after treating this section of DNA with the restriction endonucleases shown in the table.

| | Restriction endonucleases | Number of DNA fragments |
|---|---|---|
| A | EcoRI | 2 |
| B | Hhal | 3 |
| C | EcoRI + Hhal | 5 |
| D | EcoRI + Hhal | 6 |

**17.** The blue dye DCPIP can be used to measure photolysis in chloroplast suspensions.

When photolysis occurs DCPIP changes from blue to colourless.

In an experiment three tubes were set up. The light conditions and contents of each tube are shown in the table.

| Tube | Light conditions | Volume of chloroplast suspension ($cm^3$) | Volume of water ($cm^3$) | Volume of DCPIP ($cm^3$) |
|---|---|---|---|---|
| P | light | 5 | 0 | 2 |
| Q | dark | 5 | 0 | 2 |
| R | light | 0 | 5 | 2 |

The tubes were left for 10 minutes and then the colour of the DCPIP in each tube was observed.

Which row in the table shows the results of this experiment?

| | Colour of DCPIP | | |
|---|---|---|---|
| | Tube P | Tube Q | Tube R |
| A | blue | blue | colourless |
| B | blue | colourless | blue |
| C | colourless | blue | blue |
| D | colourless | blue | colourless |

**18.** The following statements describe events occurring during photosynthesis:

1. Carbon dioxide combines with RuBP.
2. ATP synthase generates ATP from ADP and Pi.
3. Hydrogen binds with the coenzyme NADP.
4. 3PG is phosphorylated by ATP.

Which of the statements identify events that occur in carbon fixation (Calvin cycle)?

A 1 and 2 only

B 1 and 4 only

C 2 and 3 only

D 3 and 4 only

**19.** Which of the following statements about carotenoids in green plants is correct?

A They increase absorption of green light by chlorophyll.

B They increase absorption of blue and red light by chlorophyll.

C They extend the range of wavelengths of light absorbed and pass hydrogen onto chlorophyll.

D They extend the range of wavelengths of light absorbed and pass energy onto chlorophyll.

**[Turn over**

**20.**

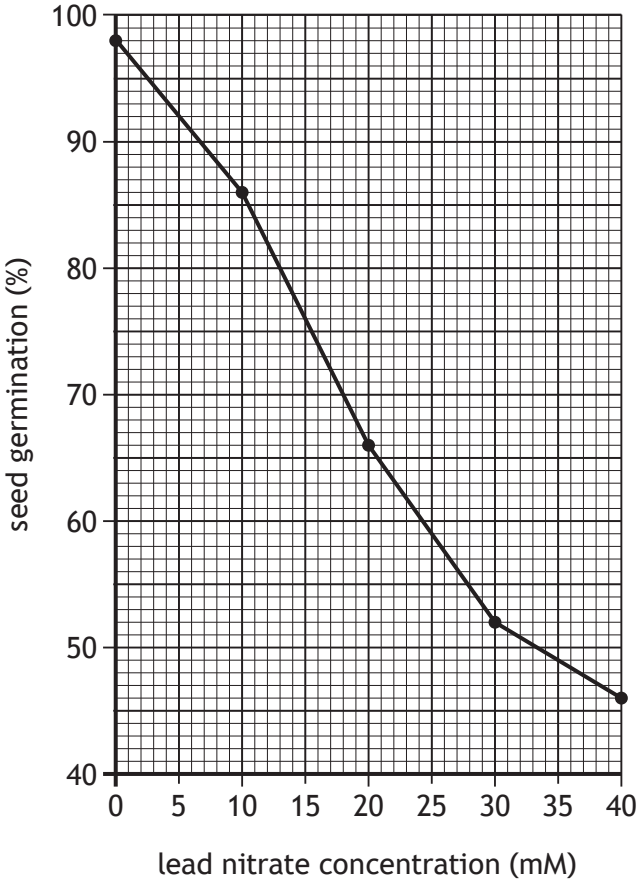

The graph shows the effect of lead nitrate concentration on seed germination of common wheat (*Triticum aestivum*).

Identify the lead nitrate concentration (mM) in which seed germination was 50% of the control.

A 18

B 20

C 33

D 35

**21.** Applications of fungicides to crops can be based on disease forecasts.

The table shows the ranges of temperature, humidity, rainfall, and light intensity that would increase the likelihood of some fungal diseases.

Which fungal disease would be most likely to occur with a temperature of 20 °C, humidity of 60%, rainfall of 9 mm, and light intensity of 6.0 units?

| Fungal disease | Temperature (°C) | Humidity (%) | Rainfall (mm) | Light intensity (units) |
|---|---|---|---|---|
| A | 10–19 | 35–60 | 5–9 | 3.9–6.5 |
| B | 14–29 | 61–85 | 0–2 | 6.1–6.4 |
| C | 16–32 | 45–83 | 8–10 | 5.3–6.3 |
| D | 11–25 | 42–95 | 7–23 | 2.5–3.1 |

**[Turn over**

**22.**

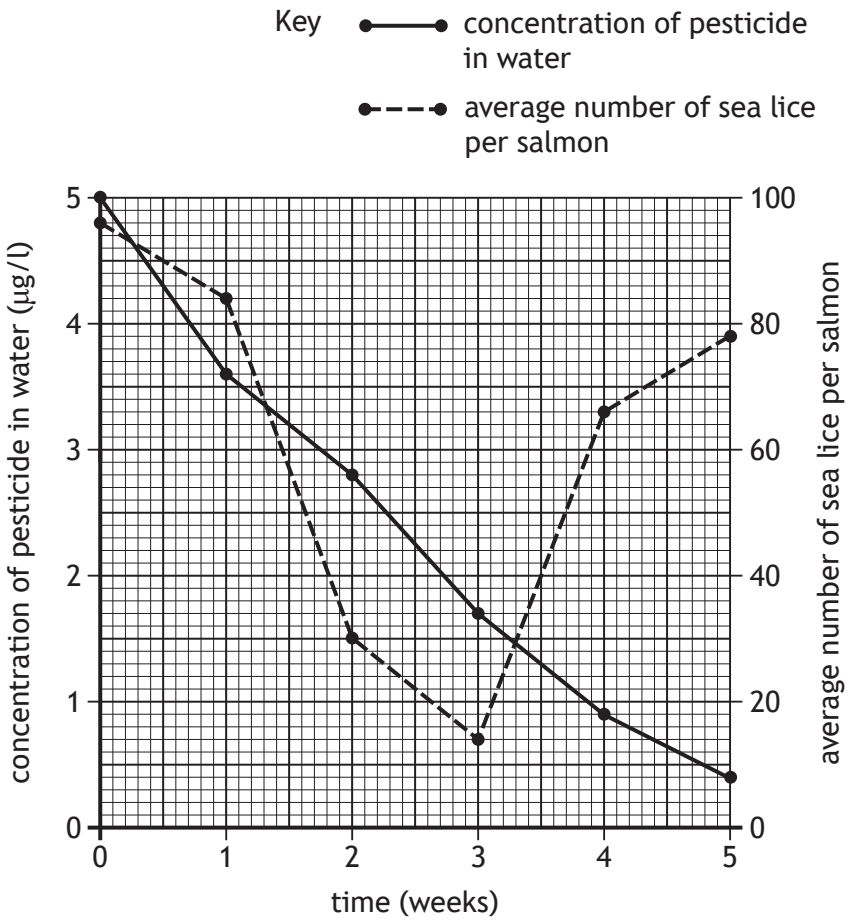

Farmed salmon are often infested with sea lice. The sea lice can be controlled by adding a pesticide to the water.

The concentration of pesticide in the water and the average number of sea lice per salmon were monitored over a 5-week period.

The results are shown in the graph.

What was the average number of sea lice per salmon when the concentration of pesticide was 1.7 μg/l?

A 0.7

B 14.0

C 17.0

D 34.0

**23.**

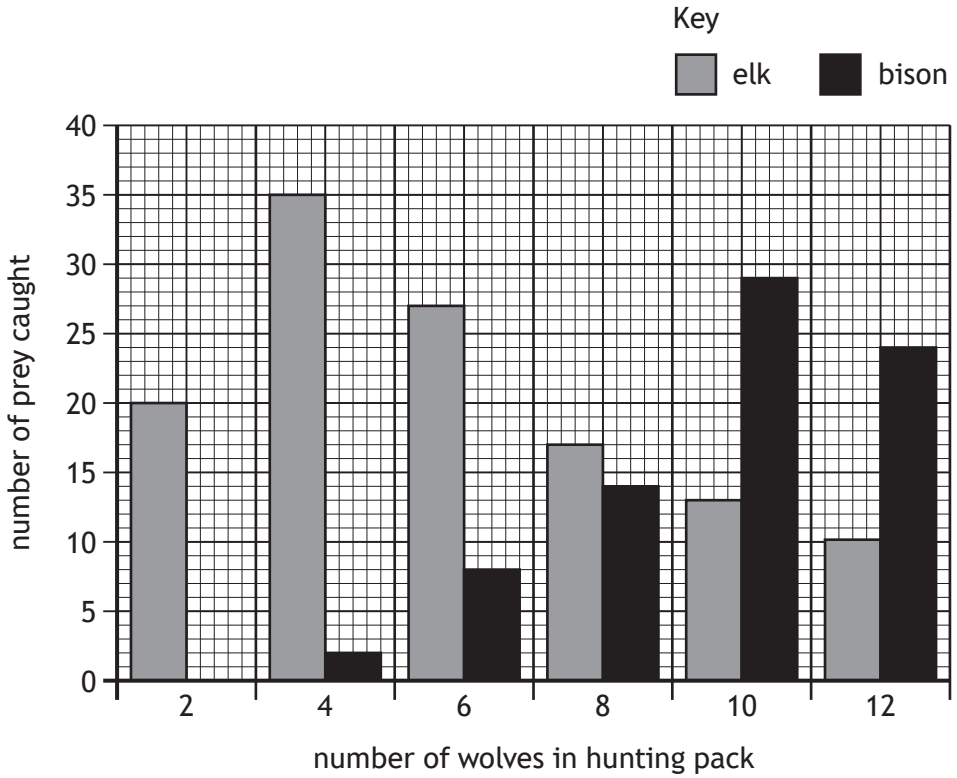

Grey wolves (*Canis lupus*) in North America hunt elk (*Cervus canadensis*) and bison (*Bison bison*). An investigation was carried out into the effect of wolf pack sizes on hunting success.

The results are shown in the bar graph.

Which of the following statements is supported by this data?

1. As the wolf pack size increases, the number of bison caught increases.
2. Wolves catch the highest total number of prey when hunting in packs of 10.
3. Wolves catch most elk when hunting in packs of 4 and most bison when hunting in packs of 10.

A 1 only

B 3 only

C 1 and 2 only

D 2 and 3 only

**[Turn over**

**24.** Primates such as chimpanzees (*Pan troglodytes*) live in large groups, in which social hierarchies exist.

Which row in the table shows the type of behaviour displayed by a dominant chimpanzee and its effect on conflict?

| | Type of behaviour | Effect on conflict |
|---|---|---|
| A | ritualistic | increases |
| B | appeasement | increases |
| C | ritualistic | decreases |
| D | appeasement | decreases |

**25.**

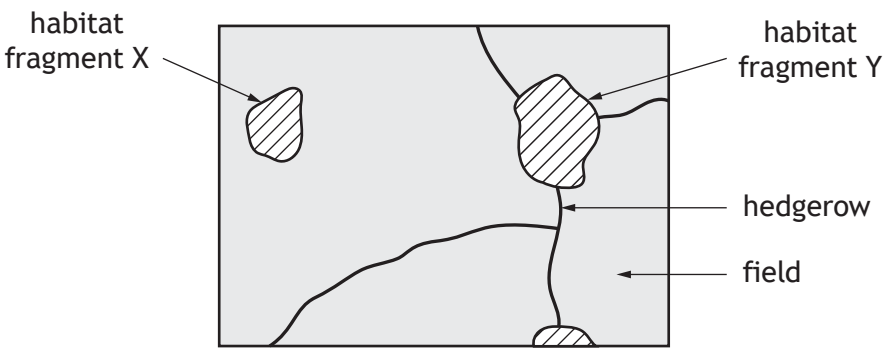

The clearing of forests for agriculture has led to habitat fragmentation. Habitat fragments are often connected by hedgerows that provide habitat corridors as shown in the diagram.

Which of the following statements about habitat fragments X and Y are correct?

1. Recolonisation after local extinctions is more likely in fragment Y than X.
2. Fragment Y is likely to have a greater species diversity than fragment X.
3. Degradation of the edges of habitat fragments X and Y is likely to reduce species diversity in both fragments.

A 1 and 2 only

B 1 and 3 only

C 2 and 3 only

D 1, 2 and 3

**[END OF QUESTION PAPER]**

FOR OFFICIAL USE

| | | | | | |
|---|---|---|---|---|---|
| | | | | | |

National Qualifications 2022

Mark

# X807/76/01

# Biology Paper 2

THURSDAY, 19 MAY

10:10 AM – 12:30 PM

*X807760 1*

**Fill in these boxes and read what is printed below.**

Full name of centre

Town

Forename(s)

Surname

Number of seat

Date of birth

Day | Month | Year

Scottish candidate number

**Total marks — 95**

Attempt ALL questions.

**You may use a calculator.**

Questions 11 and 16 contain a choice.

Write your answers clearly in the spaces provided in this booklet. Additional space for answers and rough work is provided at the end of this booklet. If you use this space you must clearly identify the question number you are attempting. Any rough work must be written in this booklet. Score through your rough work when you have written your final copy.

Use **blue** or **black** ink.

Before leaving the examination room you must give this booklet to the Invigilator; if you do not, you may lose all the marks for this paper.

SQA ©

*X807760101*

DO NOT WRITE IN THIS MARGIN

**Total marks — 95**

**Attempt ALL questions**

**Questions 11 and 16 contain a choice**

**1.**

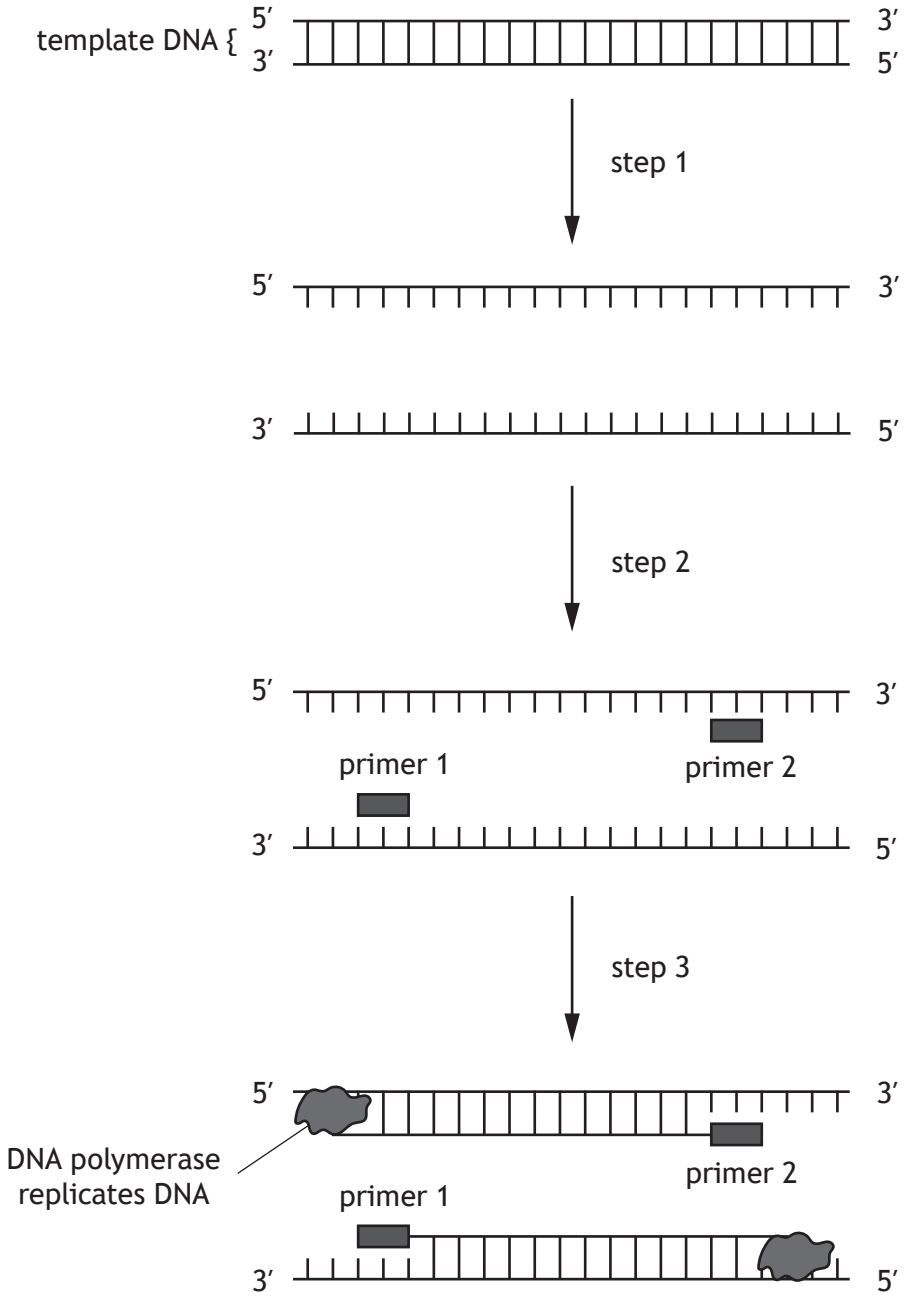

Sections of DNA can be amplified using the polymerase chain reaction (PCR).

The steps in one cycle of PCR are shown.

MARKS | DO NOT WRITE IN THIS MARGIN

**1. (continued)**

(a) (i) Give a temperature for step 1 to occur. **1**

_____ °C

(ii) Describe one role of the primers in PCR. **1**

_____

_____

(b) (i) The diagram shows the role of DNA polymerase in PCR.

Name another enzyme necessary for DNA replication in cells.

Suggest why this enzyme is **not** required for step 3 in PCR. **2**

Name _____

Suggestion _____

_____

_____

_____

(ii) Explain why DNA polymerase extracted from human cells would not replicate DNA in PCR. **1**

_____

_____

(c) State one practical application of PCR. **1**

_____

_____

**[Turn over**

MARKS | DO NOT WRITE IN THIS MARGIN

**2.**

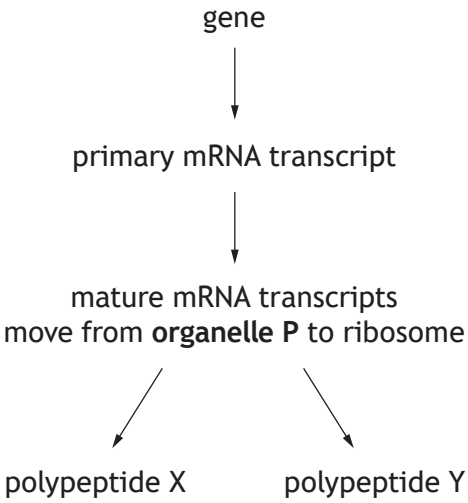

Cell growth depends on the transcription of genes and translation into protein. The processes of transcription of a gene and translation are represented in the diagram.

(a) Name organelle P. **1**

_____

(b) Alternative splicing of the primary mRNA transcript has occurred.

(i) Use evidence from the diagram to support this statement. **1**

_____

_____

(ii) Describe the process of alternative RNA splicing. **1**

_____

_____

MARKS | DO NOT WRITE IN THIS MARGIN

**2. (continued)**

(c) An investigation was carried out into transcription and translation in human cells. The cells were cultured in a growth medium containing radioactive uracil. This allows the uracil to be detected in any molecule it is used to synthesise.

Explain why ribosomes would contain radioactive uracil. **1**

_____

_____

**[Turn over**

MARKS | DO NOT WRITE IN THIS MARGIN

**3.** Evolution by natural selection is more rapid in prokaryotes than eukaryotes.

*Staphylococcus aureus* is a species of bacteria that causes infections in humans. A strain of this bacteria, MRSA, has evolved to become resistant to many antibiotics.

(a) Explain why evolution by natural selection is more rapid in prokaryotes. **1**

(b) Use your knowledge of natural selection to explain how the use of antibiotics has led to the evolution of MRSA. **2**

MARKS | DO NOT WRITE IN THIS MARGIN

**3. (continued)**

(c) The table shows the number of hospital deaths in a region of the UK as a result of infections caused by MRSA and non-resistant *Staphylococcus aureus* from 2005 to 2016.

| | **Number of hospital deaths caused by *Staphylococcus aureus*** | |
|---|---|---|
| **Year** | **MRSA** | **Non-resistant *Staphylococcus aureus*** |
| 2005 | 258 | 71 |
| 2007 | 272 | 71 |
| 2010 | 112 | 72 |
| 2013 | 107 | 70 |
| 2016 | 93 | 71 |

(i) Describe the overall trend in the number of deaths caused by MRSA and non-resistant *Staphylococcus aureus* infections from 2005 to 2016. **2**

MRSA _____

_____

_____

Non-resistant
*Staphylococcus aureus* _____

_____

(ii) Control measures were introduced in hospitals to reduce the spread of MRSA.

Using information from the table, suggest a year that these measures may have been introduced. **1**

_____

(iii) Treatment of MRSA is more successful when the individual's genomic sequence is used to select the most effective drug.

Name this approach. **1**

_____

MARKS | DO NOT WRITE IN THIS MARGIN

**4.**

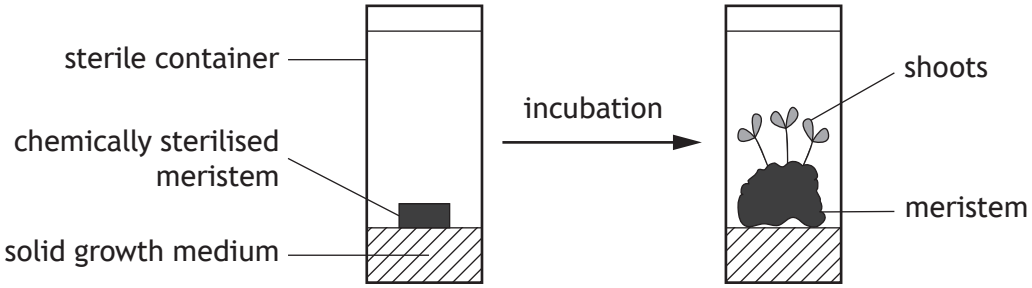

Plant tissue culture is a technique used to produce plants, which is carried out under sterile conditions to prevent growth of microorganisms.

In an investigation to study root and shoot formation a meristem was placed on solid growth medium as shown and left to incubate.

(a) Shoots were produced as a result of cellular differentiation.

(i) Describe how unspecialised cells in the meristem differentiate into specialised cells. **1**

_____

_____

(ii) New meristem cells would form in addition to shoots.

Name the cell process responsible for this. **1**

_____

(b) Suggest why shoot growth would be reduced if the investigation was set up in non-sterile conditions. **2**

_____

_____

_____

MARKS | DO NOT WRITE IN THIS MARGIN

**4. (continued)**

(c)

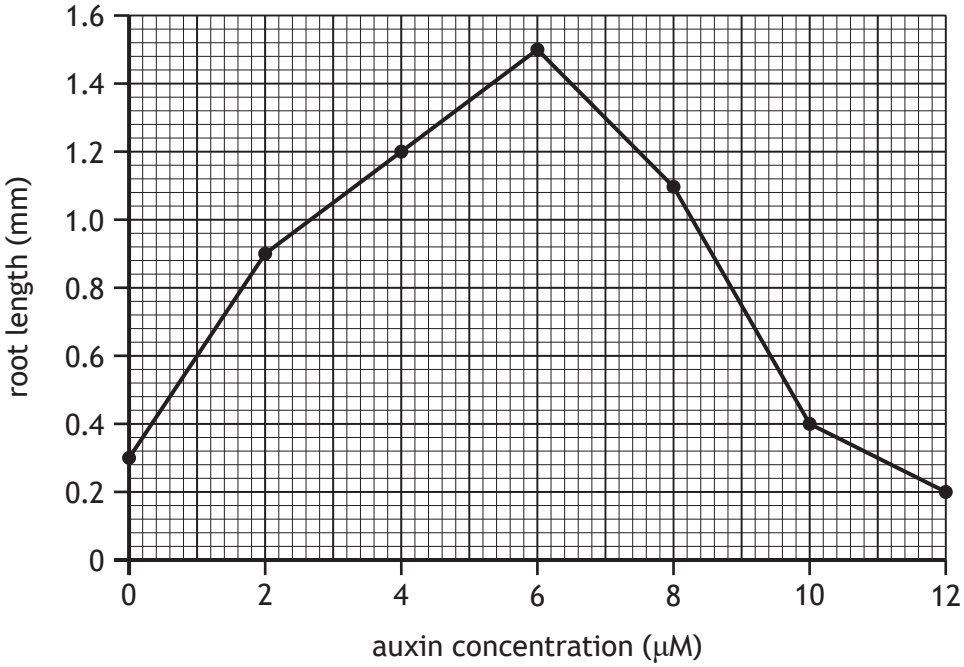

A plant growth substance called auxin can be added to the growth medium to stimulate root formation by meristems.

A second investigation was carried out to determine the effect of auxin concentration on root length.

The results are shown in the graph.

(i) Calculate the average increase in root length per μM of auxin between 0 and 6 μM. **1**

*Space for calculation*

_____ mm/μM

(ii) Identify an auxin concentration at which the growth of roots is inhibited. **1**

_____ μM

**[Turn over**

MARKS | DO NOT WRITE IN THIS MARGIN

**5.** Two sub-populations of squirrel are descendants of an original population that was divided when the Colorado River formed the Grand Canyon.

(a) (i) Name the type of isolation barrier that divided the original squirrel population. **1**

_____

(ii) Explain how the presence of the barrier could lead to the evolution of two new species of squirrel. **2**

_____

_____

_____

_____

(iii) Name the type of speciation that may occur. **1**

_____

(b) Suggest why the formation of the Grand Canyon is more likely to lead to speciation in ground animals than birds. **1**

_____

_____

(c) Give the meaning of the term species. **1**

_____

_____

MARKS | DO NOT WRITE IN THIS MARGIN

**6.**

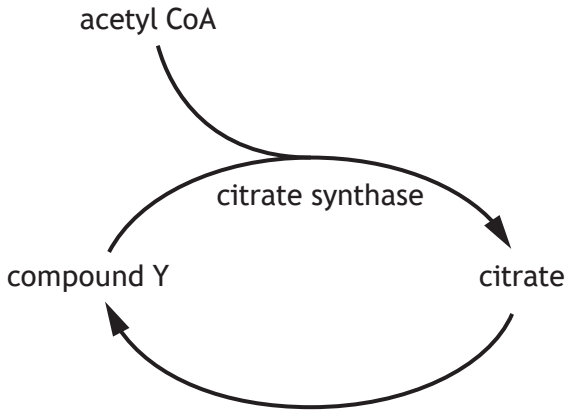

The diagram shows some steps in the citric acid cycle in human muscle cells.

(a) State the exact location of the citric acid cycle within cells. **1**

_____

(b) Name compound Y. **1**

_____

(c) Succinyl CoA is an intermediate in the citric acid cycle and has a similar shape to acetyl CoA.

Suggest how an increase in the concentration of succinyl CoA could decrease the activity of the enzyme citrate synthase. **1**

_____

_____

(d) During strenuous exercise oxygen concentration in muscle cells decreases and the cells carry out fermentation.

Name a product of fermentation in muscle cells. **1**

_____

**[Turn over**

MARKS | DO NOT WRITE IN THIS MARGIN

**7.** A study was carried out to compare the metabolic rates of different animals. The body mass and metabolic rate of each animal are shown in the table.

| Animal | Body mass (kg) | Metabolic rate (kJ/kg/day) |
|---|---|---|
| Wood pigeon | 0.3 | 414.0 |
| Collared dove | 0.2 | 447.0 |
| Roe deer | 45.0 | 96.0 |
| Red deer | 200.0 | 57.5 |
| Herring gull | 1.5 | 220.0 |

(a) Describe the relationship between the body mass of animals and their metabolic rate. **1**

_____

_____

(b) Calculate how many times greater the metabolic rate of a wood pigeon is compared to a red deer. **1**

*Space for calculation*

_____ times greater

(c) State why metabolic rate was expressed as per kg. **1**

_____

_____

(d) Name a piece of equipment used in measuring metabolic rate. **1**

_____

MARKS | DO NOT WRITE IN THIS MARGIN

**7. (continued)**

(e) (i) Describe the arrangement of the heart chambers in a bird. **1**

(ii) Explain how the arrangement of its heart chambers supports a bird's high metabolic rate. **2**

**[Turn over**

MARKS | DO NOT WRITE IN THIS MARGIN

**8.** Freshwater crocodiles (*Crocodylus johnsoni*) in Northern Australia aestivate for up to three months. A study was carried out to investigate aestivation in freshwater crocodiles. The body temperature, metabolic rate, and air temperature were recorded.

The results are shown in the table.

| Month | Average body temperature (°C) | Average metabolic rate (kJ/kg/day) | Average air temperature (°C) |
|---|---|---|---|
| August | 25.9 | 36.0 | 26.2 |
| September | 27.9 | 26.1 | 28.0 |
| October | 27.8 | 26.5 | 27.5 |
| November | 28.9 | 25.7 | 29.5 |
| December | 28.7 | 36.7 | 28.9 |

(a) (i) Using information from the table, identify the three-month period when the crocodiles were aestivating. **1**

_____

(ii) Crocodiles are conformers.

Use information from the table to support this statement. **1**

_____

_____

(b)

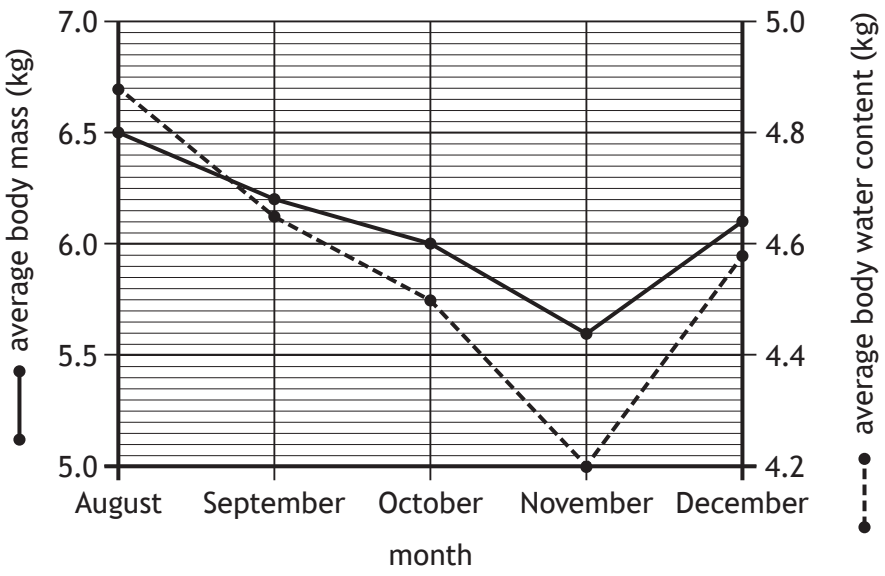

The graph shows the average body mass and the average body water content of the crocodiles between August and December.

MARKS | DO NOT WRITE IN THIS MARGIN

**8. (b) (continued)**

(i) **Using values from the graph**, describe the changes in the average body mass of the crocodiles between August and December. **2**

_____

_____

_____

_____

(ii) Calculate the average body water content of the crocodiles in November as a percentage of their average body mass. **1**

*Space for calculation*

_____ %

(c) **Using information from the table and the graph:**

(i) calculate the average energy consumption per day of a crocodile in October. **1**

*Space for calculation*

_____ kJ/day

(ii) state the average metabolic rate when the average body mass was 5.6 kg. **1**

_____ kJ/kg/day

**[Turn over**

DO NOT WRITE IN THIS MARGIN

**9.** The bacterium *Bacillus subtilis* (*B. subtilis*) produces antibiotics.

A study was carried out to compare the viable cell count and antibiotic concentration of two cultures of *B. subtilis* (A and B) grown under different conditions.

The results are shown in the graphs.

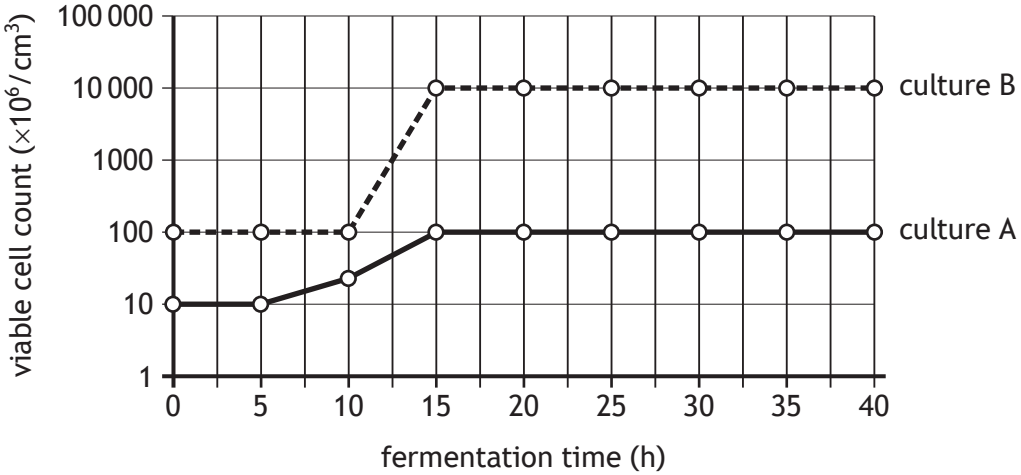

**Graph 1**

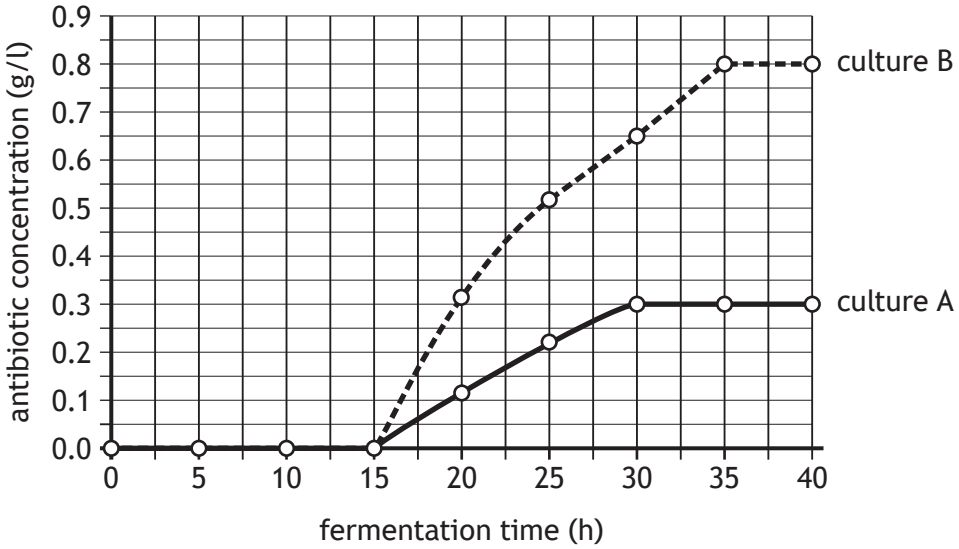

**Graph 2**

(a) **Using information in Graph 1** state the duration of the lag phase in culture A. **1**

_____ hours

MARKS | DO NOT WRITE IN THIS MARGIN

**9. (continued)**

(b) **Using information in Graph 2** calculate the simplest whole number ratio of the antibiotic concentration in culture A to culture B at 30 hours. **1**

*Space for calculation*

_____ : _____
culture A culture B

(c) **Using information in both graphs** state the total viable cell count in culture A when its antibiotic concentration first reached 0.3 g/l. **1**

_____cells $\times 10^6$ per $cm^3$

(d) Antibiotics are secondary metabolites.

(i) **Use evidence from both graphs** to support this statement. **1**

_____

_____

_____

(ii) Describe an ecological advantage to *B. subtilis* of producing antibiotics in its natural environment. **1**

_____

_____

(e) Name a culture condition that would be controlled when producing antibiotics in a fermenter. **1**

_____

**[Turn over**

MARKS | DO NOT WRITE IN THIS MARGIN

**10.**

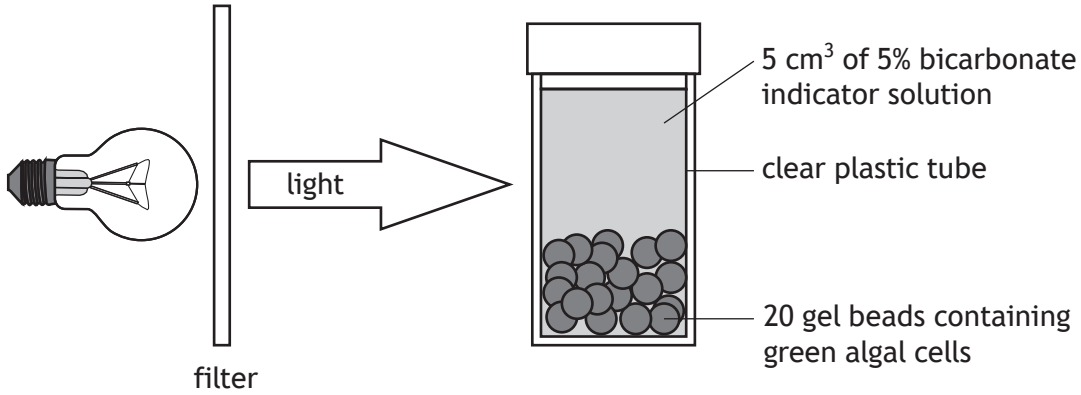

An investigation was carried out to determine the wavelength of light at which the rate of photosynthesis in algal cells was greatest.

Algal cells were immobilised in gel beads and immersed in bicarbonate indicator solution. As the cells carry out photosynthesis, the colour of the indicator changes. This colour change can be measured using a colorimeter. The higher the colorimeter reading, the higher the rate of photosynthesis.

Tubes were set up as shown, each with a different filter that allowed a different wavelength of light through.

After 60 minutes, the gel beads were removed from the tubes and colorimeter readings taken.

The results are shown in the table.

| Wavelength of light (nm) | Colorimeter reading (units) |
|---|---|
| 400 | 0.40 |
| 450 | 0.82 |
| 500 | 0.24 |
| 550 | 0.20 |
| 600 | 0.34 |
| 650 | 0.96 |
| 700 | 0.22 |

(a) (i) Identify one variable, not already mentioned, which would have to be controlled so that a valid conclusion could be drawn. **1**

_____

(ii) Suggest how the investigation could be improved to ensure that the algal cells are only exposed to light from the lamp. **1**

_____

_____

MARKS | DO NOT WRITE IN THIS MARGIN

**10. (continued)**

(b)

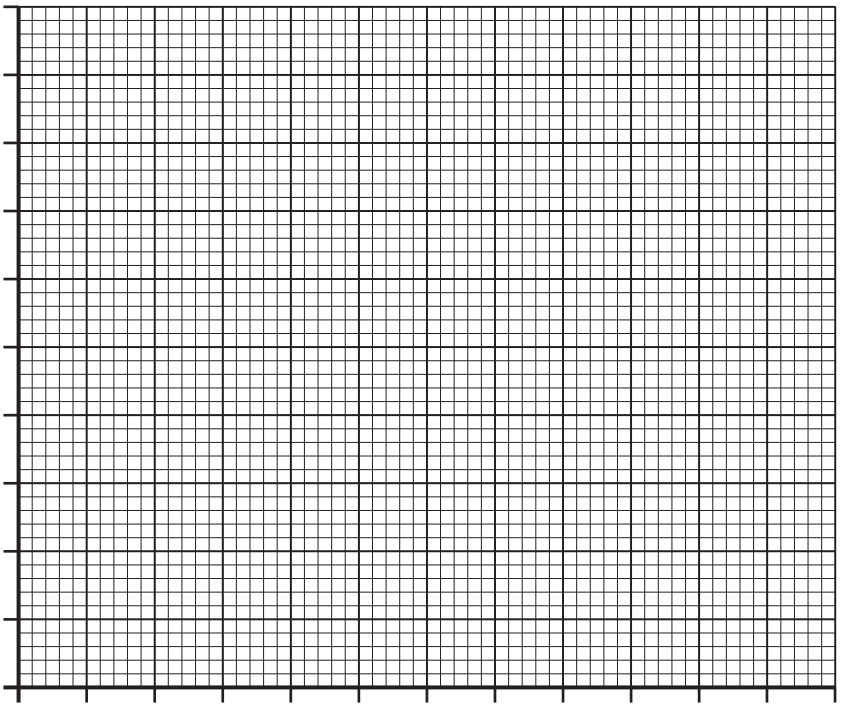

On the grid, complete the line graph using the results from the table. **2**

(Additional graph paper, if required, can be found on *page 32*.)

400

(c) (i) State the conclusion from the results of this investigation. **1**

_____

_____

(ii) Describe how the experimental procedure could be improved to increase the reliability of the results. **1**

_____

_____

**[Turn over**

MARKS | DO NOT WRITE IN THIS MARGIN

**10. (continued)**

(d) Some species of algae live under floating surface plants. These surface plants have high levels of chlorophyll, which absorb mostly red and blue light.

Suggest how the species of algae living under floating surface plants are still able to photosynthesise. **2**

_____

_____

_____

_____

MARKS | DO NOT WRITE IN THIS MARGIN

**11.** Attempt **either A or B**. Write your answer in the space below.

**A** Write notes on problems with the use of chemicals to control pests and biological control methods to overcome these problems. **4**

**OR**

**B** Write notes on behavioural indicators of poor animal welfare. **4**

**You may use labelled diagrams where appropriate.**

**[Turn over**

DO NOT WRITE IN THIS MARGIN

**12.** Crops such as buckwheat (*Fagopyrum esculentum*) grown in exposed regions can be damaged by the wind. Long roots help anchor crop plants in the soil, minimising damage in windy conditions.

A field trial was carried out to compare the mass of grain produced and root length of four cultivars of buckwheat, Q, R, S and T.

The plots in the trial were set up as shown in the diagram.

| | | | |
|---|---|---|---|
| **Q** | **R** | **S** | **T** |
| **S** | **T** | **Q** | **R** |
| **R** | **Q** | **S** | **T** |
| **T** | **S** | **R** | **Q** |

Each plot had the same area and contained 500 buckwheat plants.

After 12 weeks the mass of grain and the root lengths were measured.

The results are shown in the table.

| Cultivar | Average mass of grain produced per plot (kg) | Average length of roots (cm) |
|---|---|---|
| Q | 1.24 | 38.2 |
| R | 3.77 | 32.6 |
| S | 3.85 | 31.3 |
| T | 4.24 | 11.8 |

MARKS | DO NOT WRITE IN THIS MARGIN

**12. (continued)**

(a) During the field trial one side of the field was more exposed to wind than the other side.

(i) Identify a design feature of the trial that eliminated this bias. **1**

_____

(ii) Describe how the investigation took into account any variability in the mass of grain and root length within plants of the same cultivar. **1**

_____

_____

(b) Cultivars Q and T were crossed to produce $F_1$ hybrids, which may be successfully grown in windy conditions.

Use information from the table to explain why these cultivars were selected. **2**

Cultivar Q _____

_____

Cultivar T _____

_____

(c) Explain why $F_1$ hybrids are not usually bred together in plant breeding programmes. **1**

_____

_____

**[Turn over**

MARKS | DO NOT WRITE IN THIS MARGIN

**13.** Corals are marine animals that have a symbiotic relationship with microscopic photosynthetic algae called zooxanthellae. They both benefit from this relationship.

The zooxanthellae live inside the coral cells and receive the light reflected from the coral.

(a) (i) Name this type of symbiotic relationship. **1**

_____

(ii) Suggest the benefit that each organism gains from the relationship. **2**

Coral _____

_____

Zooxanthellae _____

_____

MARKS | DO NOT WRITE IN THIS MARGIN

**13. (continued)**

(b) Coral bleaching occurs when zooxanthellae leave the coral and the coral loses its colour and dies.

The sea temperatures in the summer and the percentage of the seabed covered by live coral were recorded around a coral reef from the year 2000.

The results are shown in the table.

| Year | Summer sea temperature (°C) | Percentage of seabed covered by live coral |
|---|---|---|
| 2000 | 27.8 | 37 |
| 2004 | 28.0 | 35 |
| 2008 | 28.5 | 30 |
| 2012 | 29.4 | |

Using evidence from the table, suggest the percentage of seabed that was covered by live coral in 2012 and justify your answer. **2**

Percentage _____

Justification _____

_____

_____

**[Turn over**

MARKS | DO NOT WRITE IN THIS MARGIN

**14.** Honeybees (*Apis mellifera*) are social insects that live in large colonies.

(a) Most of the bees in a colony are sterile and co-operate to raise the young in the colony.

(i) Name the type of bees that raise the young. **1**

_____

(ii) Explain why this behaviour can be described as kin selection and state an advantage to the bees of raising the young. **2**

Explanation _____

_____

Advantage _____

_____

(iii) Describe one other role of these sterile bees. **1**

_____

**14. (continued)**

(b)

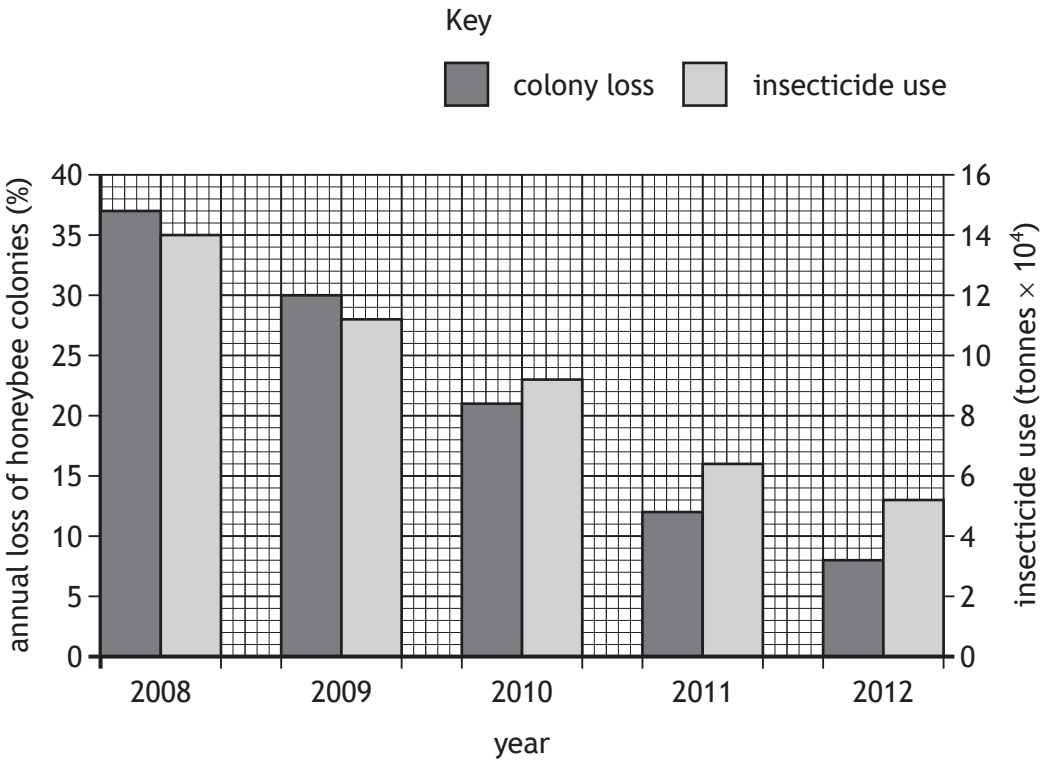

Insecticides are used to control crop pests. The graph shows the insecticide use and annual loss of honeybee colonies in the USA during each year from 2008 until 2012.

(i) At the beginning of 2009, the number of colonies in the USA was $2.5 \times 10^6$.

Calculate the number of colonies at the end of 2009. **1**

*Space for calculation*

_____ colonies

(ii) Describe the relationship between insecticide use and annual loss of honeybee colonies between years 2008 and 2012. **1**

_____

_____

**[Turn over**

MARKS | DO NOT WRITE IN THIS MARGIN

**15.** The Galapagos Islands have a high level of biodiversity. Non-native goats were introduced to the islands by humans. The goats out-competed the native Galapagos giant tortoises for food and spread rapidly across each island. As a result, the populations on some of the islands have been eliminated.

(a) (i) Using the information given, state why goats are considered to be an invasive species. **1**

_____

_____

(ii) Other than out-competing them for resources, give a reason why invasive species have a negative impact on native species. **1**

_____

_____

(iii) The bottleneck effect is occurring in the populations of tortoises on many of the Galapagos Islands.

Describe the impact of the bottleneck effect on these tortoise populations. **2**

_____

_____

_____

_____

(b) The population of giant tortoises on one of the islands has been increased by releasing breeding pairs of the same species.

State which component of biodiversity was increased by releasing breeding pairs and explain your answer. **2**

Component _____

Explanation _____

_____

MARKS | DO NOT WRITE IN THIS MARGIN

**16.** Attempt **either A or B**. Write your answer in the space below and on *pages 30* and *31*.

**A** Write notes on metabolism under the following headings:

(i) features of metabolic pathways and types of reactions **6**

(ii) roles of proteins embedded in membranes of cells. **2**

**OR**

**B** Write notes on:

(i) regulators **3**

(ii) thermoregulation by negative feedback in response to an **increase** in body temperature. **5**

**You may use labelled diagrams where appropriate.**

**[Turn over**